Name: _____

Fractions of a Set

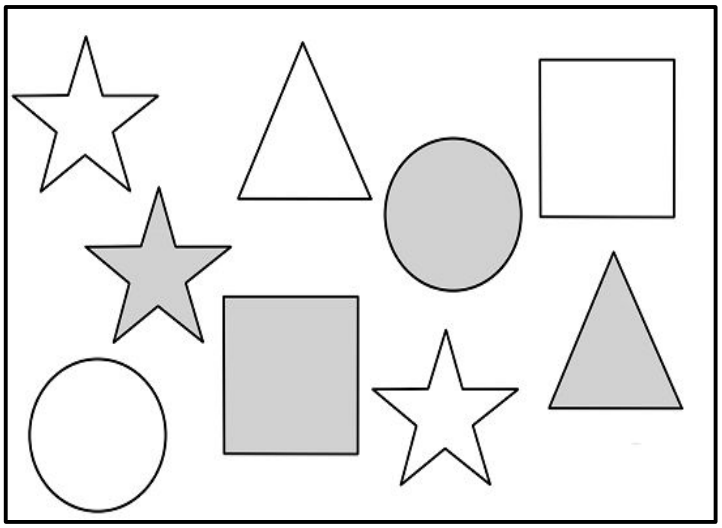

1. What fraction of the shapes are triangles? _____

2. What fraction of the stars are gray? _____

3. What fraction of the circles are white? _____

4.

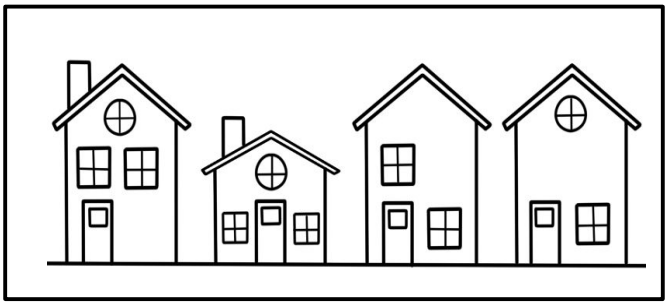

What fraction of the houses have a chimney? _____

5. What fraction of the houses have two or more windows? _____

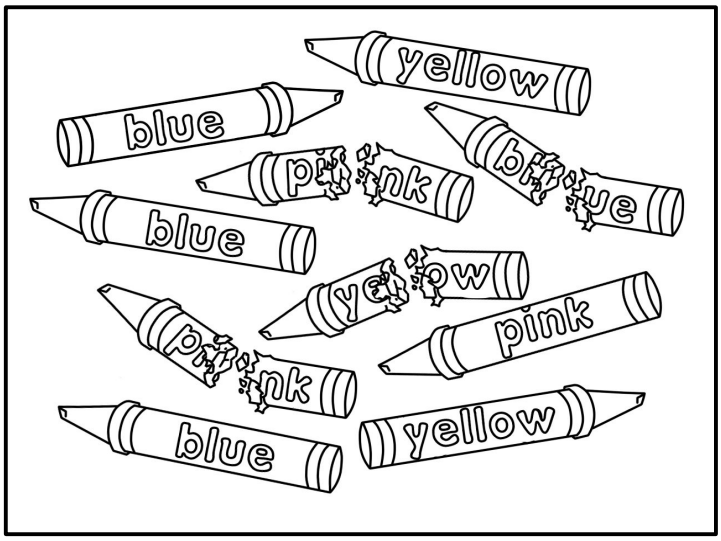

6. What fraction of the crayons are broken? _____

7. What fraction of the crayons are yellow? _____

8. What fraction of the pink crayons are broken? _____

ANSWER KEY

Fractions of a Set

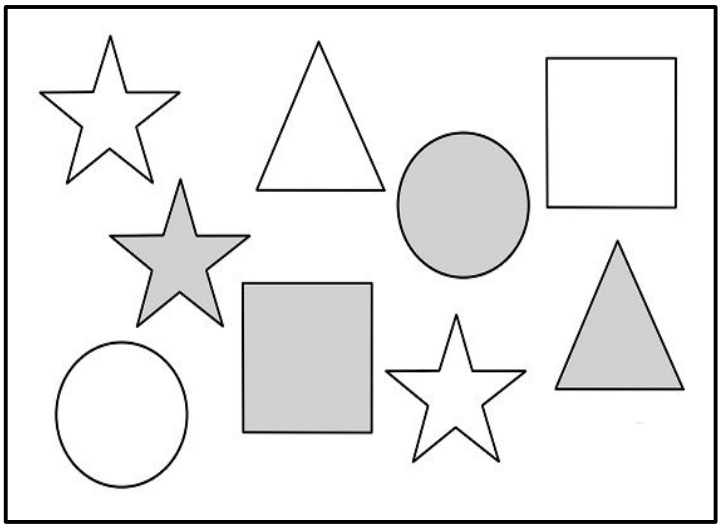

1. What fraction of the shapes are triangles? **2/9**

2. What fraction of the stars are gray? **1/3**

3. What fraction of the circles are white? **1/2**

4.

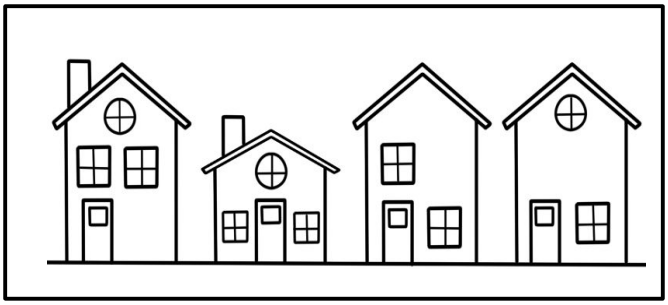

What fraction of the houses have a chimney? **2/4 or 1/2**

5. What fraction of the houses have two or more windows? **4/4 or 1**

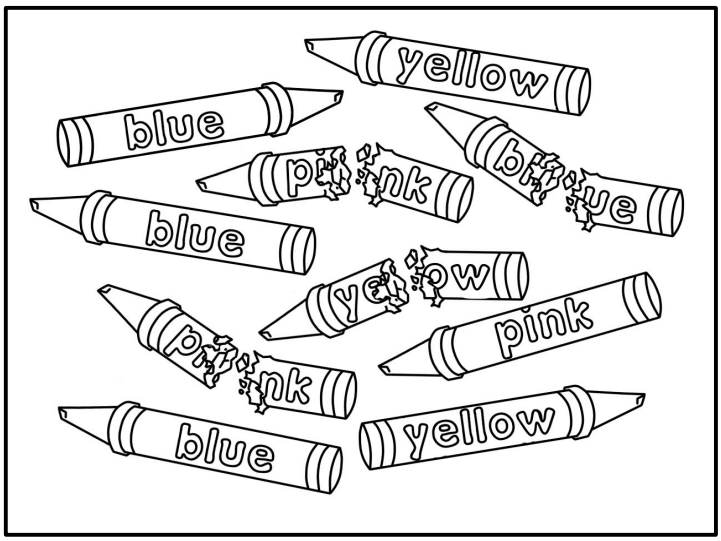

6. What fraction of the crayons are broken? **4/10 or 2/5**

7. What fraction of the crayons are yellow? **3/10**

8. What fraction of the pink crayons are broken? **2/3**